Name: _____

Identify Coins

Draw lines to match the pictures of the coins to their correct names and values.

Coin	Name	Value
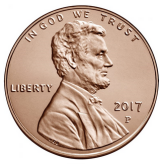	quarter	25 cents
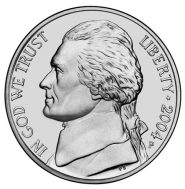	dime	1 cent
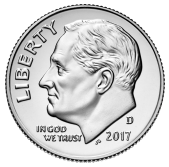	penny	5 cents
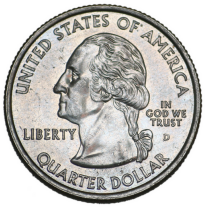	nickel	10 cents

Write the name and value of each coin below.

Coin	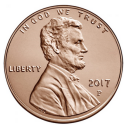	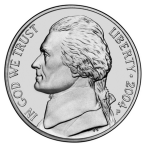	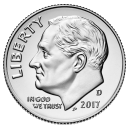	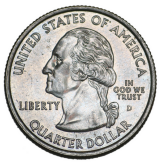
Name	_____	_____	_____	_____
Value	_____	_____	_____	_____

EICA CREDIT UNION